Activity 3: Shorter Set of Readings

Name: _____ **Date:** _____

Reading 1: Overall State of the Economy

Your group will specialize in the overall state of the economy. Study the next three graphs that show the unemployment rate and real GDP for the United States from 2005 until the present. You will focus on trying to answer the following question:

Does the economy currently need more stimulus?

Each graph will have questions for your group to analyze. After your group has analyzed the two graphs, you will discuss the answer to the main question.

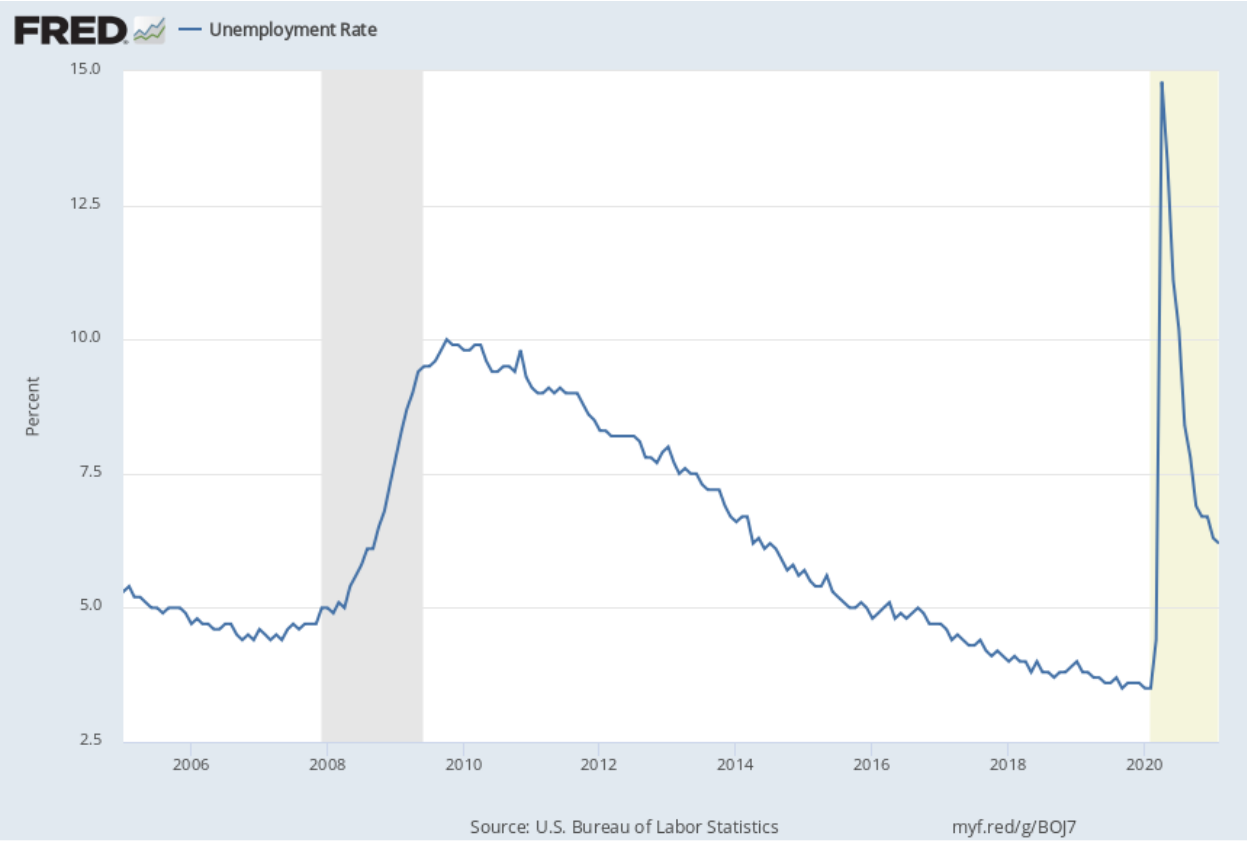

Unemployment Rate

U.S. Bureau of Labor Statistics, Unemployment Rate [UNRATE], retrieved from FRED, Federal Reserve Bank of St. Louis; https://fred.stlouisfed.org/series/UNRATE, , December 8, 2020.

- How does the increase in unemployment compare to the Great Recession of 2008?
- How quickly has unemployment recovered compared to the Great Recession of 2008?
- Has unemployment completely recovered since the beginning of the pandemic?

Copyright © Council for Economic Education

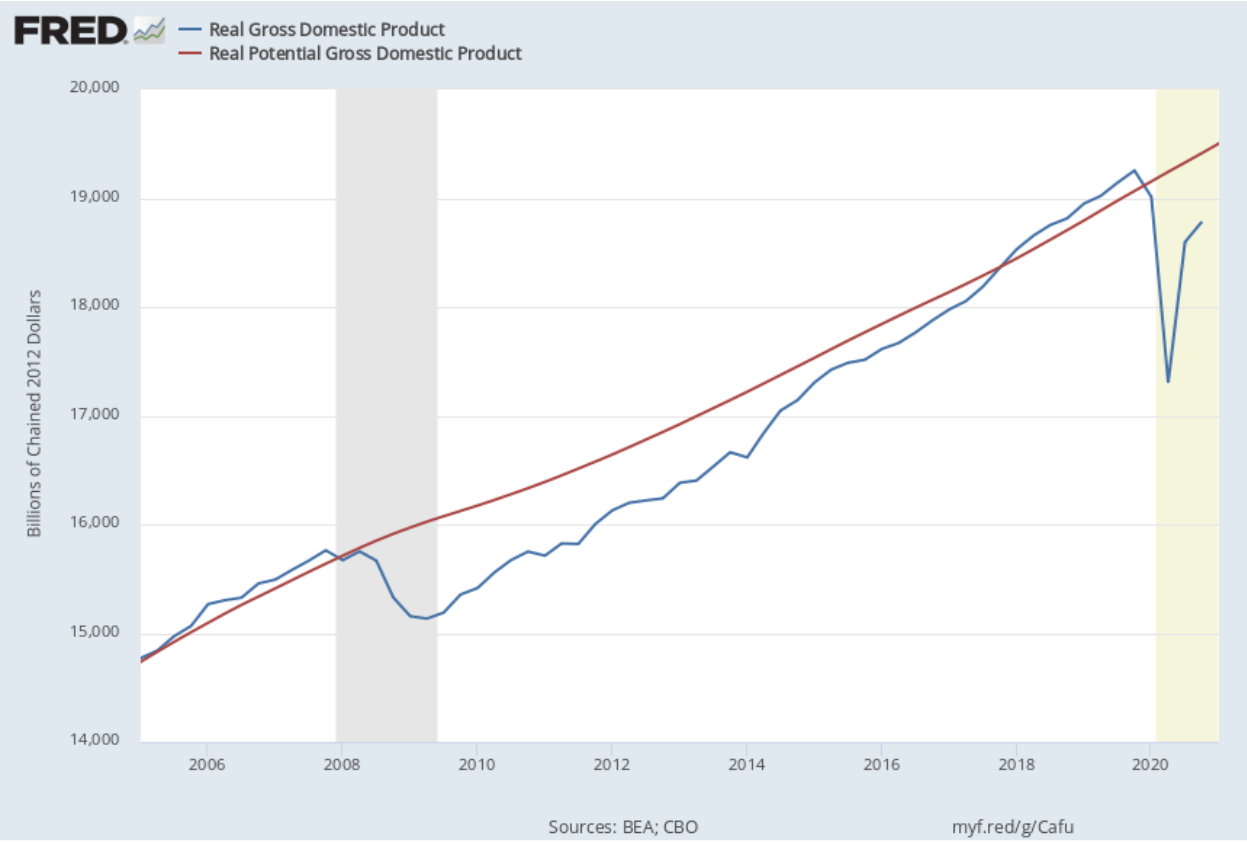

Real Gross Domestic Product

U.S. Bureau of Economic Analysis, Real Gross Domestic Product [GDPC1], retrieved from FRED, Federal Reserve Bank of St. Louis; https://fred.stlouisfed.org/series/GDPC1, March 19, 2021.

- Is the size of the economy as measured by real GDP above or below real potential GDP (real potential GDP is an estimate of the capacity of the economy)?
- How quickly has real GDP recovered compared to the Great Recession of 2008?

Copyright © Council for Economic Education

Reading 2: Impact on Businesses and People

Your group will specialize in how businesses and people are doing during the pandemic. Study the next two graphs that show business closures and stress measures. You will focus on trying to answer the following question:

Are households and businesses stressed and in need of help?

Each graph will have questions for your group to analyze. After your group has analyzed the two graphs, you will discuss the answer to the main question.

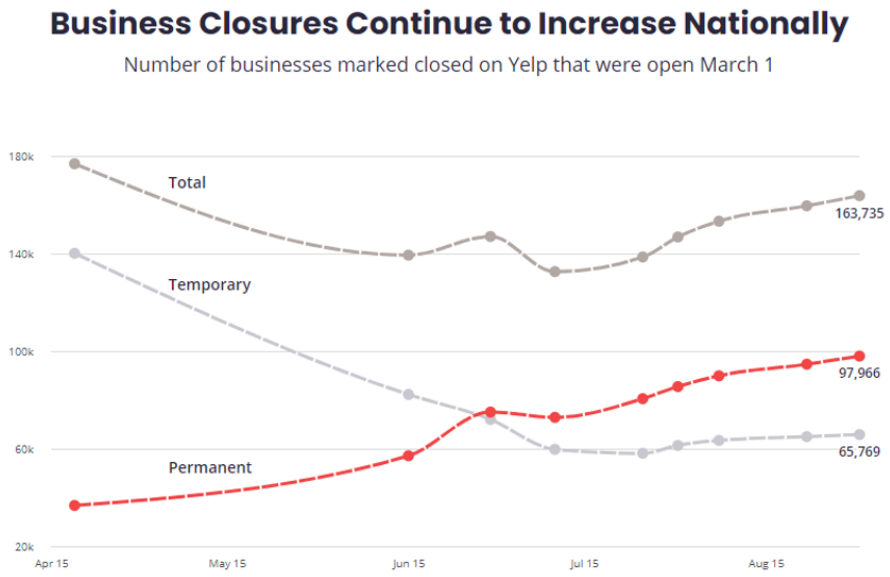

Yelp Data, Yelp: Local Economic Impact Report, September 2020, https://www.yelpeconomicaverage.com/business-closures-update-sep-2020, accessed on December 9, 2020.

- How are business closures measured in this graph? What kind of businesses are generally on Yelp?
- What is the trend in the total number of businesses that are closed?
- What is the trend in the total number of businesses that are permanently closed?

Copyright © Council for Economic Education

Symptoms of Anxiety Disorder or Depressive Disorder in Households

	Value in %
Pre Pandemic Comparison	11.0
Apr 23 - May 5	35.9
May 7 - May 12	34.4
May 14 - May 19	33.9
May 21 - May 26	34.3
May 28 - June 2	35.5
June 4 - June 9	36.1
June 11 - June 16	36
June 18 - June 23	36.1
June 25 - June 30	37.8
July 2 - July 7	39
July 9 - July 14	40.3
July 16 - July 21	40.9
Aug 19 - Aug 31	36.4
Sep 2 - Sep 14	36.2
Sep 16 - Sep 28	37.2
Sep 30 - Oct 12	37.5
Oct 14 – Oct 26	37.8
Oct 28 – Nov 9	41.4
Nov 11 – Nov 23	42.6
Nov 25 – Dec 7	41.4
Dec 9 – Dec 21	42.4
Jan 6 – Jan 18	41.1
Jan 20 – Feb 1	41.5
Feb 3 – Feb 15	39.2
Feb 17 – Mar 1	38.9

U.S. Census Bureau, Household Pulse Survey 2020, Anxiety and Depression, https://www.cdc.gov/nchs/covid19/pulse/mental-health.htm, accessed March 19, 2021.

- Are symptoms of anxiety disorder or depressive disorder higher or lower than before the pandemic?
- Have the symptoms increased or decreased since April when the recent surveys began?

Copyright © Council for Economic Education

Reading 3: Crowding out and interest rates

Your group will specialize in the effects of government borrowing on interest rates. Study the following short article and a graph of historical interest rates. You will focus on trying to answer the following question:

Based on historical levels, are high interest rates currently a concern?

After reading the article and examining the data, you will discuss the answer to the main question.

Article: Crowding Out and the Federal Budget Deficit

A federal budget deficit occurs when the federal government's outlays (payments) are larger than their receipts (revenues). When the federal government runs a deficit, it must borrow to cover the shortfall. The federal government borrows by having the Treasury Department issue Treasury bills, notes and bonds. People buy these securities from the Treasury and receive regular interest payments from the Treasury until the security matures. By buying these Treasury securities, people are loaning money to the federal government. Because the U.S. government is considered to be a very secure investment risk, the interest rate paid by the federal government tends to be low relative to other investments such as corporate bonds.

One possible problem with the government borrowing funds from the public is that this might cause interest rates to rise. As the government wants to borrow more and more funds, people may not want to loan their money to the government unless they are paid a higher interest rate.

As interest rates rise, this means that not only will the government pay more to borrow money, it means that businesses will also pay more to borrow money. If interest rates are high, businesses may not be able to borrow money to fund their investment projects like expanding their factories or updating their software. When this happens, economists say that private investment is being "crowded out" by federal government borrowing. A government budget deficit will lower private investment and slow economic growth if the borrowing significantly increases interest rates.

- How does the federal government borrow funds?
- What might happen to interest rates if federal government borrowing increases?
- What is meant by crowding out?
- Because businesses borrow funds to fund expansions and improvements what will happen to economic growth if interest rates rise significantly?
- How can you tell if crowding out is a problem?

Copyright © Council for Economic Education

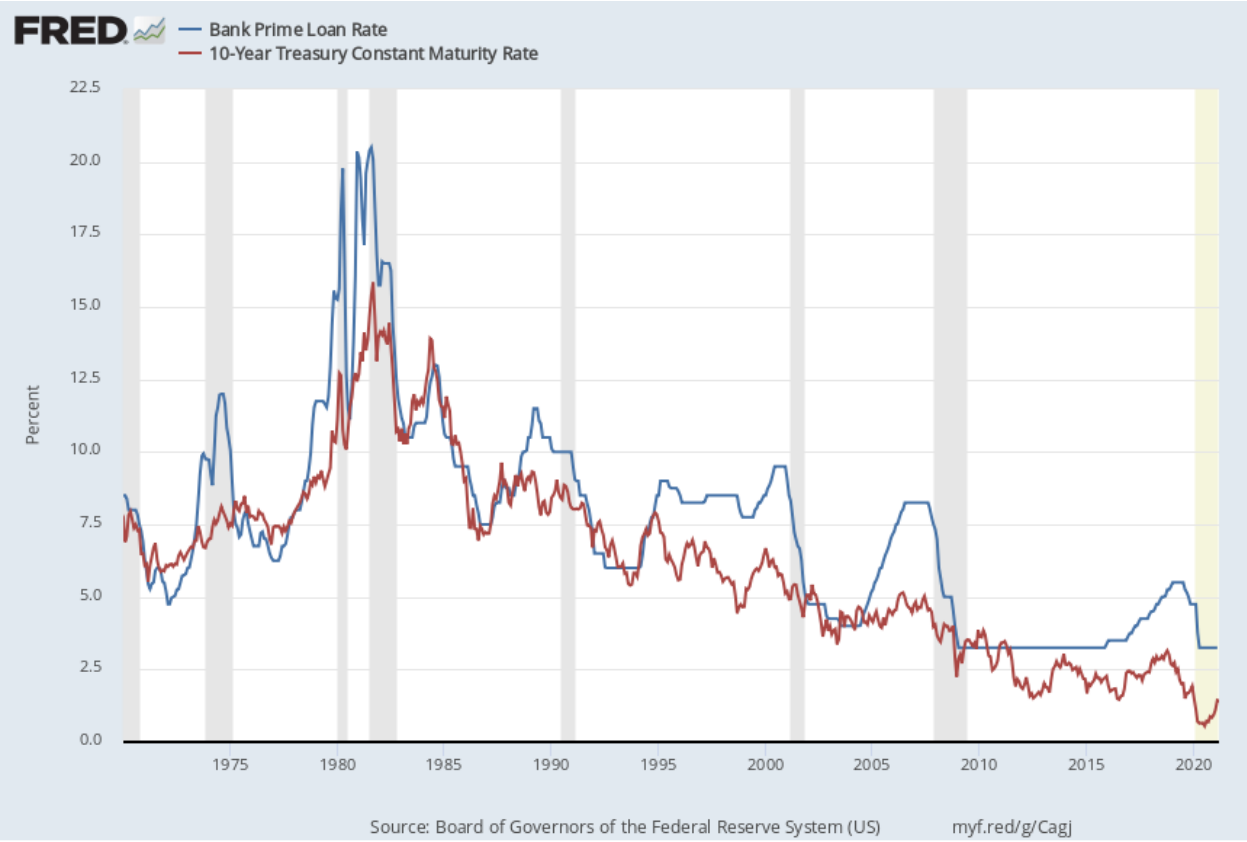

Historical interest rates

Board of Governors of the Federal Reserve System (US), Bank Prime Loan Rate [MPRIME], retrieved from FRED, Federal Reserve Bank of St. Louis; https://fred.stlouisfed.org/series/MPRIME, March 19, 2021.

Board of Governors of the Federal Reserve System (US), 10-Year Treasury Constant Maturity Rate [DGS10], retrieved from FRED, Federal Reserve Bank of St. Louis; https://fred.stlouisfed.org/series/DGS10, December 9, 2020.

Notes: The prime loan rate is the interest rate banks charge their best customers for loans. The 10-year Treasury Constant Maturity Rate represents the interest rate on 10-year Treasury Notes.

- Have interest rates (measured in the graph by the interest rates for businesses and federal government) increased or decreased over the last 40 years? Over the last 20 years?
- Would you describe current interest rates as relatively high or relatively low?

Copyright © Council for Economic Education

Reading 4: Opportunity Cost of Interest

Your group will specialize in how big an expense interest payments are in the federal budget. Study the following table and graph that describe the federal budget. You will focus on trying to answer the following question:

Based on current and historical measures, are interest payments currently a concern to the overall federal budget?

Each table or graph will have questions for your group to analyze. After your group has analyzed the two items, you will discuss the answer to the main question.

Budget breakdown

	2019 ($ Trillion)	2019 (% of GDP)	2020 ($ Trillion)
Revenue	3.5	16.3%	3.4
Total Spending	4.4	21.0%	6.6
Mandatory Spending	2.7	12.9%	4.6
Discretionary Spending	1.3	6.3%	1.7
Interest	0.4	1.8%	0.3
Deficit	1.0	4.6%	3.3

CBO, 10 Year Budget Projections, https://www.cbo.gov/data/budget-economic-data. The numbers here reproduce the tables detailing CBO's budgetary projections that appear in the agency's September 2020 report An Update to the Budget Outlook: 2020 to 2030.

- Is interest a large portion of the federal government's budget?
- Did total spending increase from 2019 to 2020? Why?

Copyright © Council for Economic Education

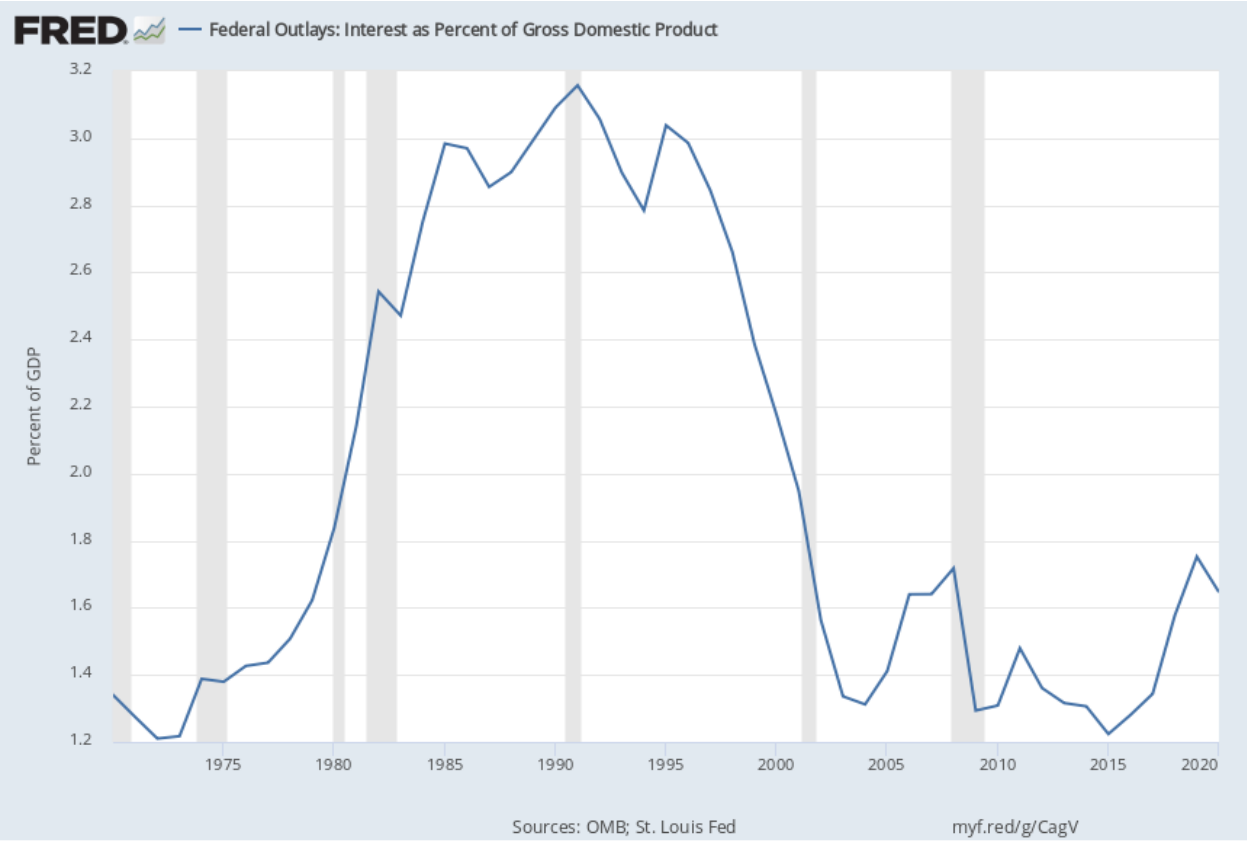

Interest as a percentage of GDP

Federal Reserve Bank of St. Louis and U.S. Office of Management and Budget, Federal Outlays: Interest as Percent of Gross Domestic Product [FYOIGDA188S], retrieved from FRED, Federal Reserve Bank of St. Louis; https://fred.stlouisfed.org/series/FYOIGDA188S, March 19, 2021.

- Historically speaking, is the total amount of interest paid on the national debt as a percentage of GDP high or low?
- What is the trend for the total amount of interest paid on the national debt recently?

Copyright © Council for Economic Education

Reading 5: How Big is the Debt?

Your group will specialize in the size of the federal debt. Study the next graph that shows the national debt. The second figure shows the components of the CARES Act. You will focus on trying to answer the following question:

Did the CARES Act expense have a big impact on the national debt?

Each graph will have questions for your group to analyze. After your group has analyzed the two diagrams, you will discuss the answer to the main question.

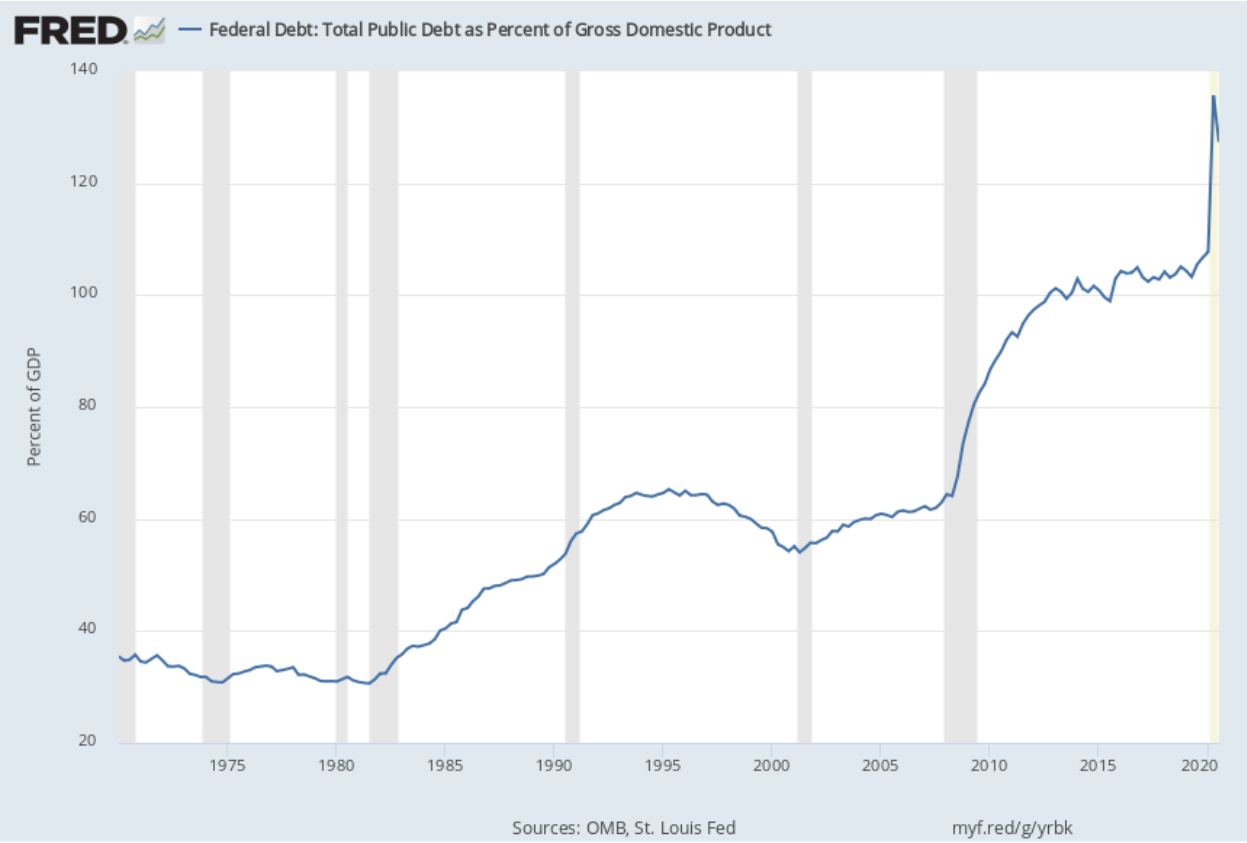

Size of National Debt (CARES included)

U.S. Office of Management and Budget and Federal Reserve Bank of St. Louis, Federal Debt: Total Public Debt as Percent of Gross Domestic Product [GFDEGDQ188S], retrieved from FRED, Federal Reserve Bank of St. Louis; https://fred.stlouisfed.org/series/GFDEGDQ188S, December 8, 2020.

- During the Great Recession 2008 and the current recession, what has happened to the national debt?
- Why did the national debt decrease in the late 1990s?
- Why did the national debt as a percentage of GDP decrease in the last measurement (what happened to GDP)?

Copyright © Council for Economic Education

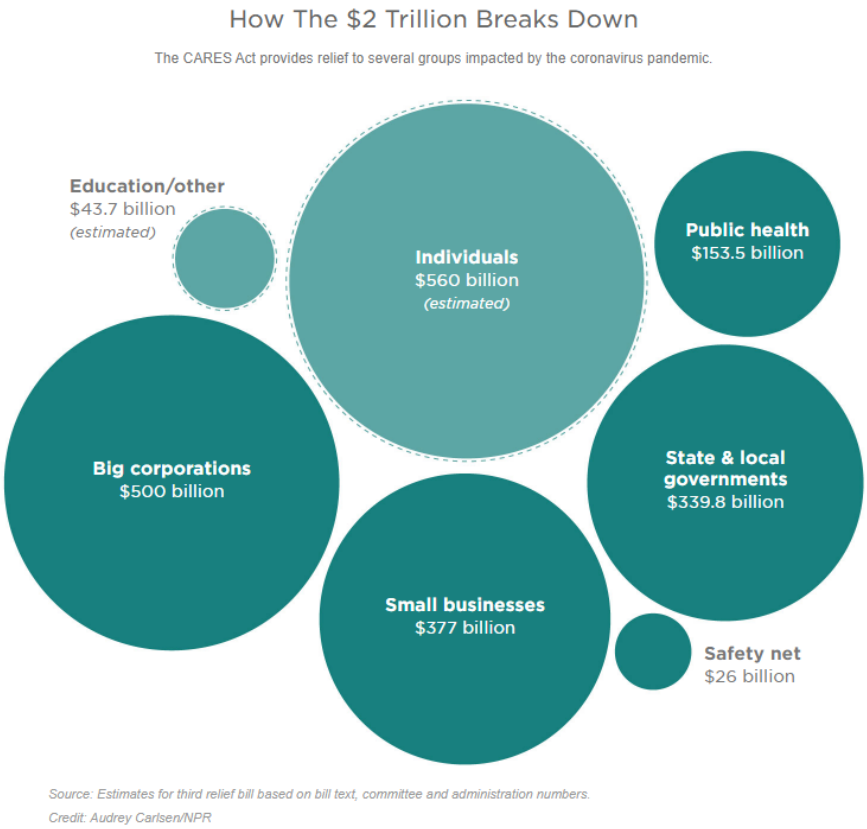

One time funding - Size of CARES Act and other proposals

Note: $2 trillion is about 9.5% of GDP. GDP was about $21 trillion before the pandemic.

https://www.npr.org/2020/03/26/821457551/whats-inside-the-senate-s-2-trillion-coronavirus-aid-package

- What are some of the components of the CARES Act? (You can go to the NPR article for more details than provided by the graphic.)
- Who is helped by the CARES Act?

Copyright © Council for Economic Education

Reading 6: Projections of the Future

Your group will specialize in what the future projections are for the future federal deficit and federal debt. Study the next two graphs that show the projected federal deficits and projected federal debt. You will focus on trying to answer the following questions:

Does a one-time intervention such as the CARES Act have a continued effect on the long-term deficit or debt?

Each graph will have questions for your group to analyze. After your group has analyzed the two diagrams, you will discuss the answer to the questions.

Deficit (before and after CARES)

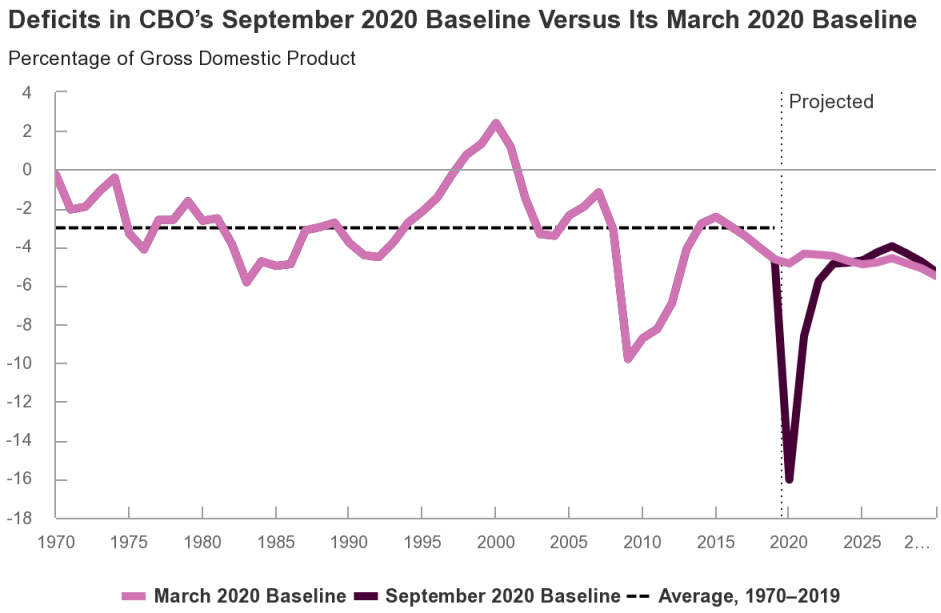

CBO, An Update to the Budget Outlook: 2020 to 2030, September 2020, https://www.cbo.gov/system/files/2020-09/56517-Budget-Outlook.pdf.

Note: The March 2020 baseline shows estimates without the CARES Act. The September 2020 baseline shows estimates that include the impacts of the CARES Act.

- Based on the projected deficits by the CBO, will the CARES Act stimulus have continued impacts on the deficit?

Copyright © Council for Economic Education

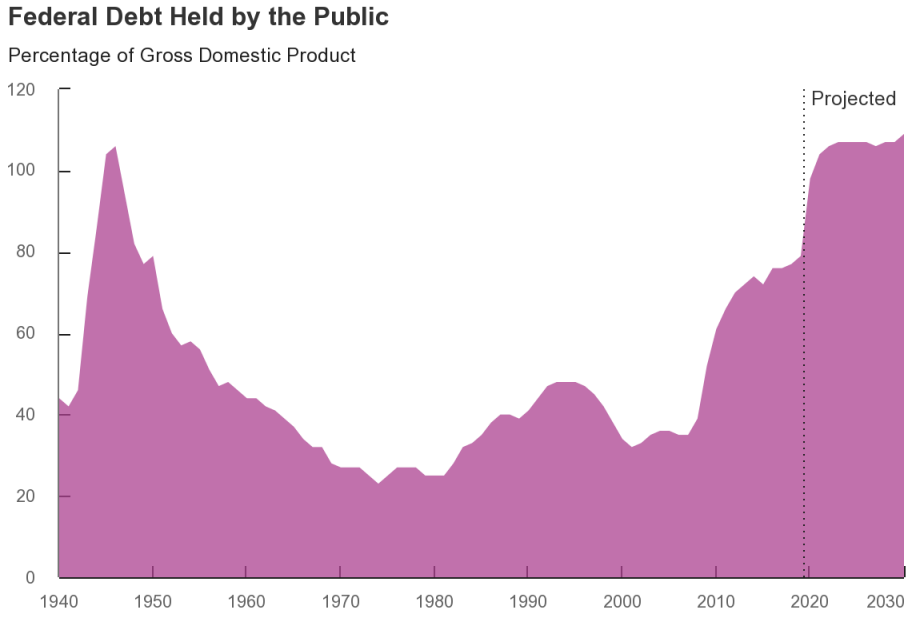

Federal Debt (with CARES)

CBO, An Update to the Budget Outlook: 2020 to 2030, September 2020, https://www.cbo.gov/system/files/2020-09/56517-Budget-Outlook.pdf.

- Based on the projected debt by the CBO, will the CARES Act stimulus have continued impacts on the debt?

Copyright © Council for Economic Education